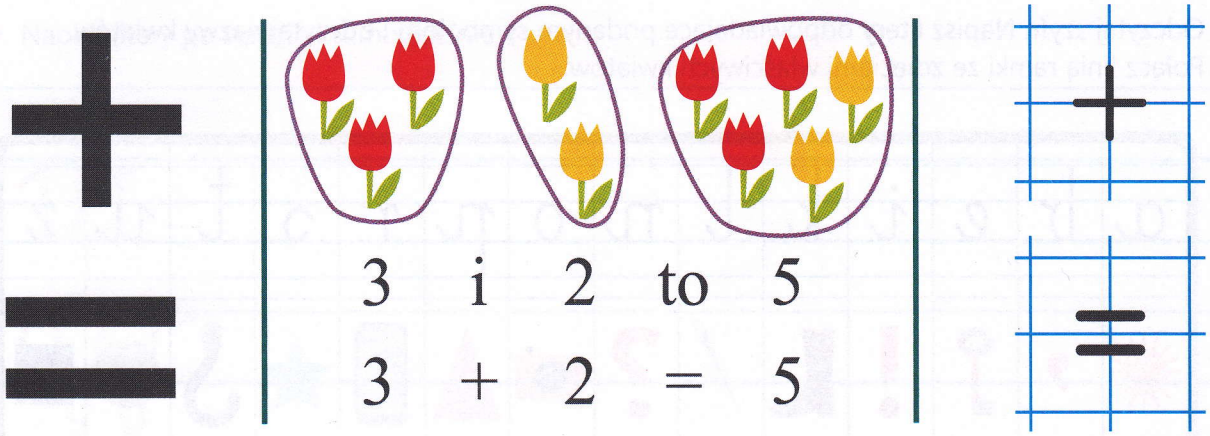

- Policz tulipany. Wpisz liczby w odpowiednie kratki. Oblicz i wpisz wynik obliczenia.

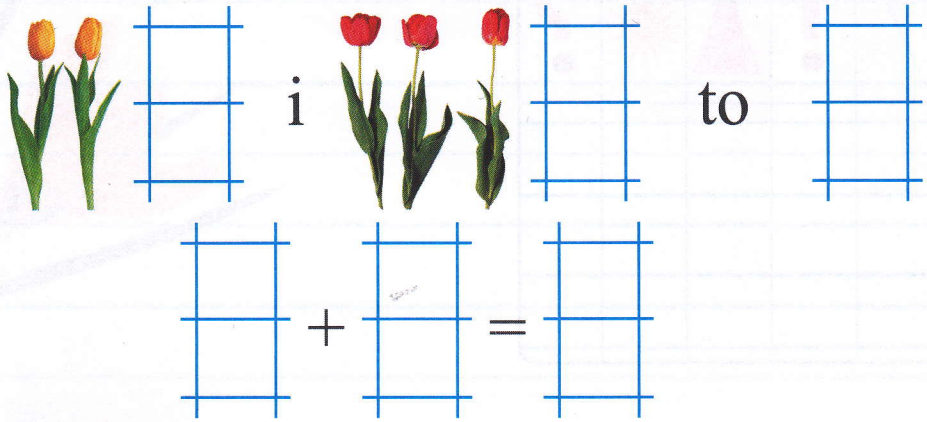

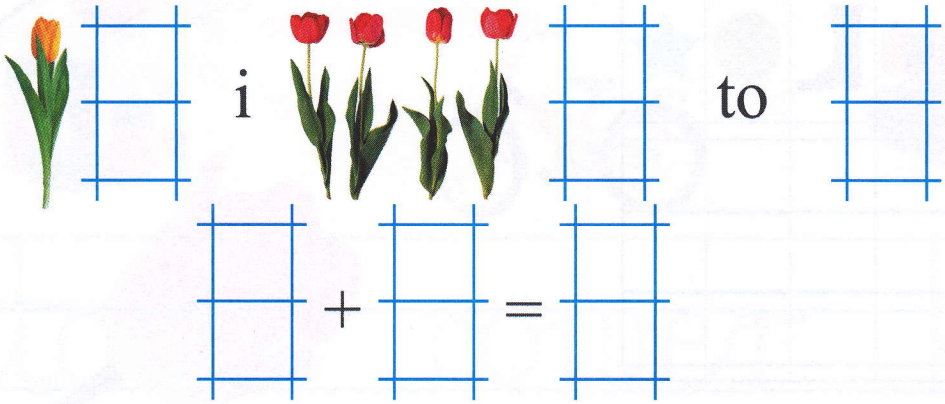

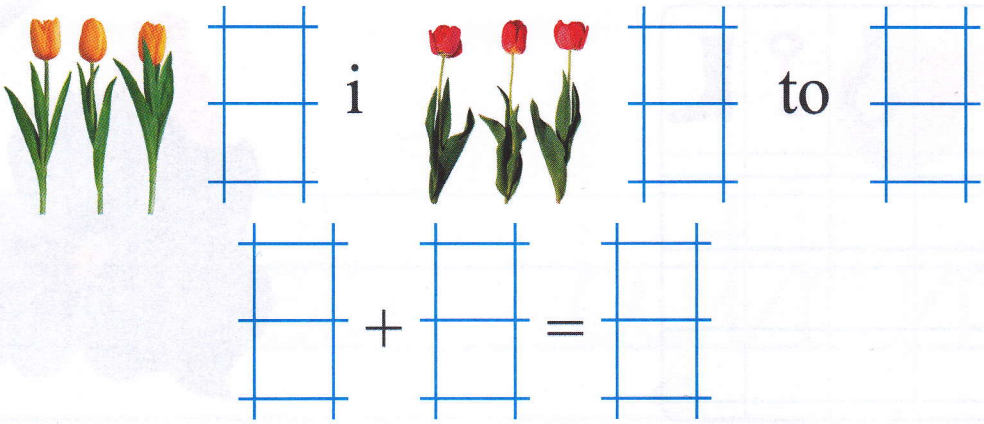